Name_____ Date_____

Intervals I

In music, an **interval** is the distance between two notes.

A **melodic interval** is the distance between two notes shich are played one at a time.

A **harmonic interval** is the distance between two notes which are played at the same time.

Melodic Intervals

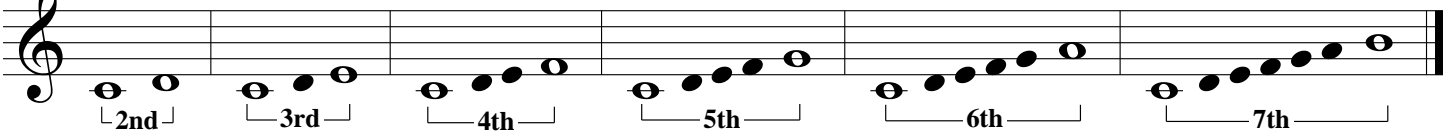

Harmonic Intervals

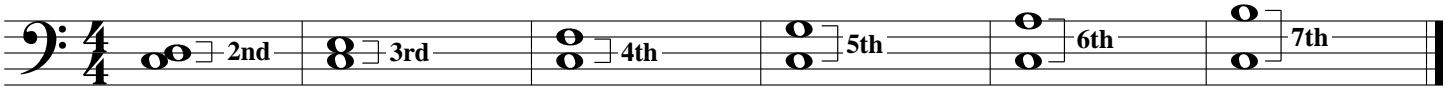

The interval between two identical notes is called a **unison**.

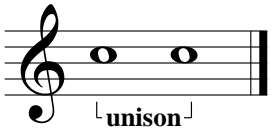

The interval of an eighth is called an **octave**.

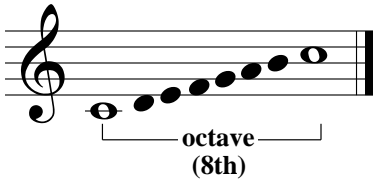

1.

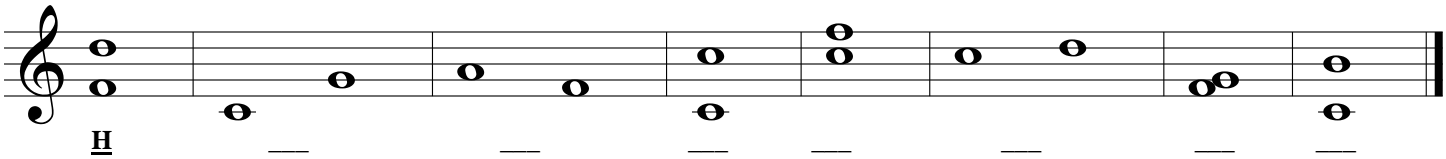

Identify the following intervals as melodic (M) or harmonic (H).

H ___ ___ ___ ___ ___ ___ ___

2.

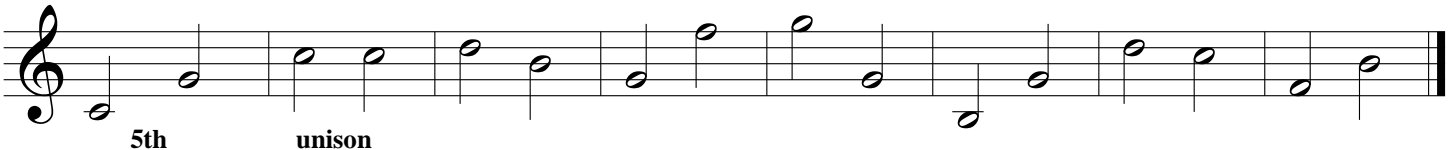

Name these melodic intervals.

5th unison ___ ___ ___ ___ ___ ___

3.

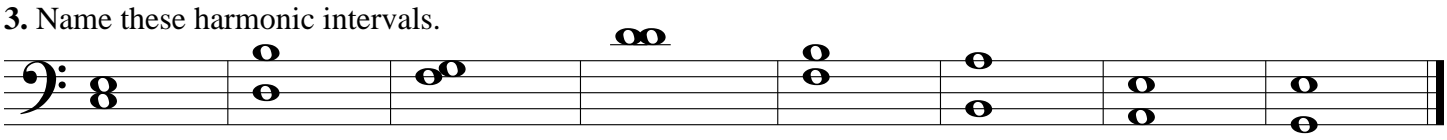

Name these harmonic intervals.

___ ___ ___ ___ ___ ___ ___ ___

4.

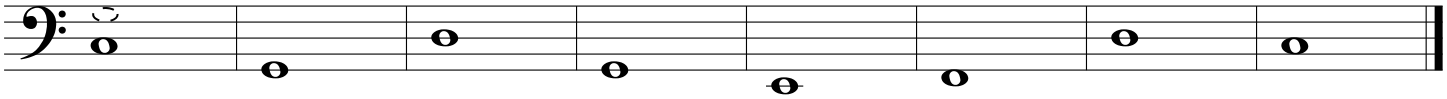

Write the indicated harmonic interval above the given note.

5th 3rd unison octave 2nd 4th 5th 7th

5.

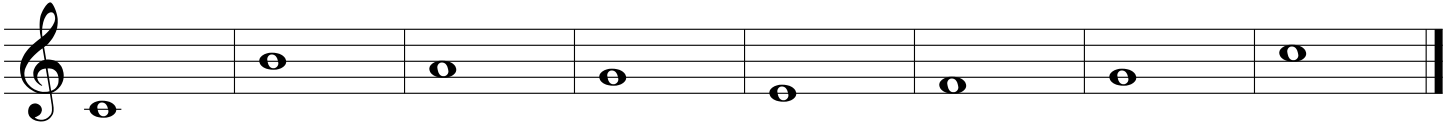

Write the indicated harmonic interval above the given note.

3rd 5th 4th 6th unison 7th octave 4th

Finale® Worksheets, Copyright © 2009 by MakeMusic, Inc.
MakeMusic grants permission to duplicate this worksheet for non-profit, educational use only, provided each copy includes this copyright notice.
Copies may not be sold or included in any materials offered for sale to the general public.